© International Baccalaureate Organization 2023

All rights reserved. No part of this product may be reproduced in any form or by any electronic or mechanical means, including information storage and retrieval systems, without the prior written permission from the IB. Additionally, the license tied with this product prohibits use of any selected files or extracts from this product. Use by third parties, including but not limited to publishers, private teachers, tutoring or study services, preparatory schools, vendors operating curriculum mapping services or teacher resource digital platforms and app developers, whether fee-covered or not, is prohibited and is a criminal offense.

More information on how to request written permission in the form of a license can be obtained from https://ibo.org/become-an-ib-school/ib-publishing/licensing/applying-for-a-license/.

© Organisation du Baccalauréat International 2023

Tous droits réservés. Aucune partie de ce produit ne peut être reproduite sous quelque forme ni par quelque moyen que ce soit, électronique ou mécanique, y compris des systèmes de stockage et de récupération d'informations, sans l'autorisation écrite préalable de l'IB. De plus, la licence associée à ce produit interdit toute utilisation de tout fichier ou extrait sélectionné dans ce produit. L'utilisation par des tiers, y compris, sans toutefois s'y limiter, des éditeurs, des professeurs particuliers, des services de tutorat ou d'aide aux études, des établissements de préparation à l'enseignement supérieur, des fournisseurs de services de planification des programmes d'études, des gestionnaires de plateformes pédagogiques en ligne, et des développeurs d'applications, moyennant paiement ou non, est interdite et constitue une infraction pénale.

Pour plus d'informations sur la procédure à suivre pour obtenir une autorisation écrite sous la forme d'une licence, rendez-vous à l'adresse https://ibo.org/become-an-ib-school/ib-publishing/licensing/applying-for-a-license/.

© Organización del Bachillerato Internacional, 2023

Todos los derechos reservados. No se podrá reproducir ninguna parte de este producto de ninguna forma ni por ningún medio electrónico o mecánico, incluidos los sistemas de almacenamiento y recuperación de información, sin la previa autorización por escrito del IB. Además, la licencia vinculada a este producto prohíbe el uso de todo archivo o fragmento seleccionado de este producto. El uso por parte de terceros —lo que incluye, a título enunciativo, editoriales, profesores particulares, servicios de apoyo académico o ayuda para el estudio, colegios preparatorios, desarrolladores de aplicaciones y entidades que presten servicios de planificación curricular u ofrezcan recursos para docentes mediante plataformas digitales—, ya sea incluido en tasas o no, está prohibido y constituye un delito.

En este enlace encontrará más información sobre cómo solicitar una autorización por escrito en forma de licencia: https://ibo.org/become-an-ib-school/ib-publishing/licensing/applying-for-a-license/.

https://xtremepape.rs/

Diploma Programme
Programme du diplôme
Programa del Diploma

Information technology in a global society
Standard level
Paper 1

18 May 2023

Zone A afternoon | **Zone B** afternoon | **Zone C** afternoon

1 hour 30 minutes

Instructions to candidates

- Do not open this examination paper until instructed to do so.
- Answer two questions. Each question is worth **[20 marks]**.
- The maximum mark for this examination paper is **[40 marks]**.

8 pages

2223 – 5512
© International Baccalaureate Organization 2023

International Baccalaureate
Baccalauréat International
Bachillerato Internacional

https://xtremepape.rs/

Answer **two** questions. Each question is worth [20 marks].

1. Intelligent transport monitoring

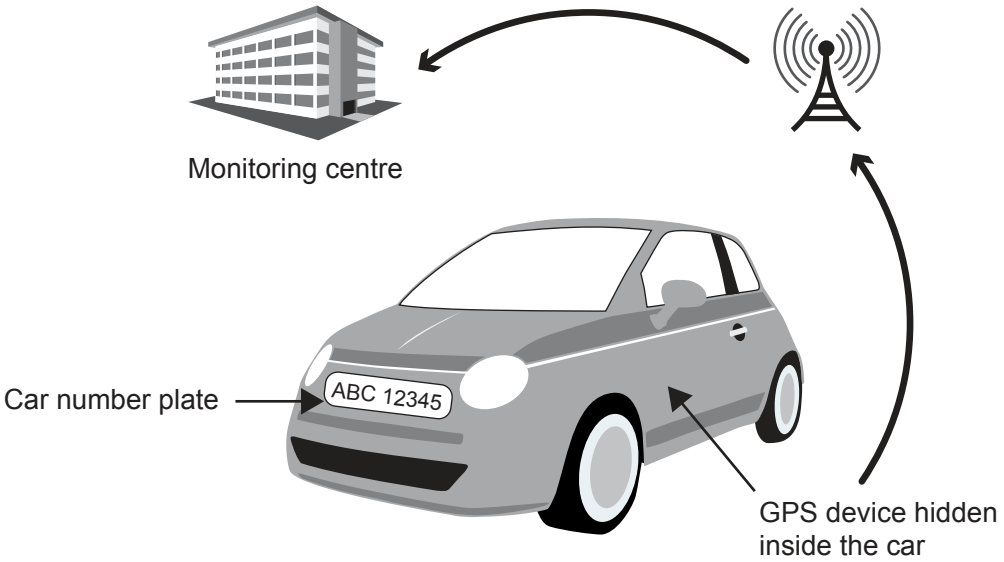

Figure 1: How the transport monitoring system works

The government of the Republic of Uganda has required all motor vehicles to be fitted with a global positioning system (GPS) device. The government has adopted this strategy to reduce crimes that often involve the use of motor vehicles. **Figure 1** shows that a GPS device can be hidden inside a car.

The GPS device within the vehicle will communicate with a monitoring centre to send the data from the car using mobile/cellphone technology. If the device is disconnected from the vehicle, an alert will be sent to the monitoring centre.

In addition to the information captured by the GPS device, there are roadside cameras that capture images of the number plates of passing cars.

This initiative is called the Intelligent Transport Monitoring System (ITMS).

However, civil liberty groups in the Republic of Uganda have raised concerns about the Intelligent Transport Monitoring System.

(a) (i) State **two** file formats that could be used for the images of car number plates. [2]

(ii) Identify **two** pieces of information, in addition to the location of the vehicle, that could be communicated from a vehicle to the monitoring centre. [2]

(iii) The government is considering using the data from the Intelligent Transport Monitoring System (ITMS) to create a model of the traffic patterns in a city.

Identify **two** factors that should be taken into account when developing this model. [2]

(This question continues on the following page)

https://xtremepape.rs/

(Question 1 continued)

(b) (i) The government also wants to use the Intelligent Transport Monitoring System (ITMS) to produce a simulation of traffic patterns.

Explain **one** benefit of producing a simulation of traffic patterns. [2]

The Ugandan government is outsourcing the development of the Intelligent Transport Monitoring System (ITMS) to a technology company in another country. This company will also develop and operate the software that monitors vehicles in the system (ITMS).

(ii) Explain **one** advantage of outsourcing the development and operation of the Intelligent Transport Monitoring System (ITMS) to a company in another country. [2]

(iii) Explain **one** disadvantage of outsourcing the development and operation of the Intelligent Transport Monitoring System (ITMS) to a company in another country. [2]

(c) Discuss whether the advantages for the government of monitoring the movement of vehicles in the Republic of Uganda outweigh the disadvantages. [8]

https://xtremepape.rs/

2. EyesOnU

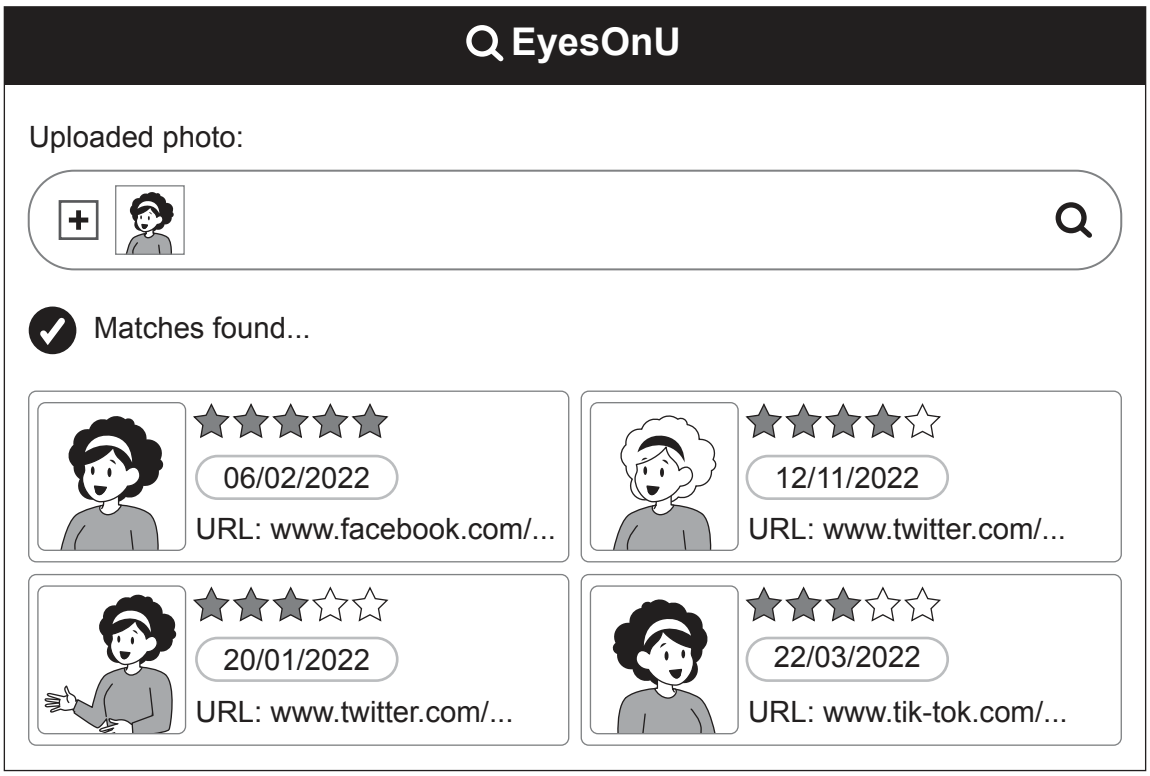

Figure 2: Example of a search on the *EyesOnU* website

EyesOnU is a facial recognition website that allows people to upload a picture of a person and find matching images on the World Wide Web. Each image found is given a rating based on how similar it is to the uploaded picture (see **Figure 2**).

EyesOnU is marketed as an online tool that allows a user to see if somebody else has used an image that includes them without their permission.

EyesOnU aims to encourage its users to behave ethically.

EyesOnU stores the data in a relational database (see **Figure 3**).

Figure 3: Part of the *EyesOnU* relational database

Users
UserID
FirstName
Surname
DateOfBirth
…

Images
ImageID
UserID
DateAndTime
…

(This question continues on the following page)

https://xtremepape.rs/

(Question 2 continued)

(a) (i) State the primary key in the Users table in **Figure 3**. [1]

(ii) State the relationship between the Users table and Images table in **Figure 3**. [1]

(iii) Identify **two** reasons for using a relational database to store this information. [2]

(iv) Describe the difference between the internet and the World Wide Web. [2]

(b) The *EyesOnU* facial recognition tool has drawn criticism from privacy campaigners who say that the tool could be used to compromise a user's privacy. *EyesOnU* has stated that their privacy policy will prevent this.

Explain **three** rules that could be included in a privacy policy for *EyesOnU*. [6]

(c) There have been concerns raised about the way people use facial recognition sites like *EyesOnU*.

To what extent is it the responsibility of the website owners **and** the users of *EyesOnU* to ensure that users act ethically? [8]

https://xtremepape.rs/

3. Fake news

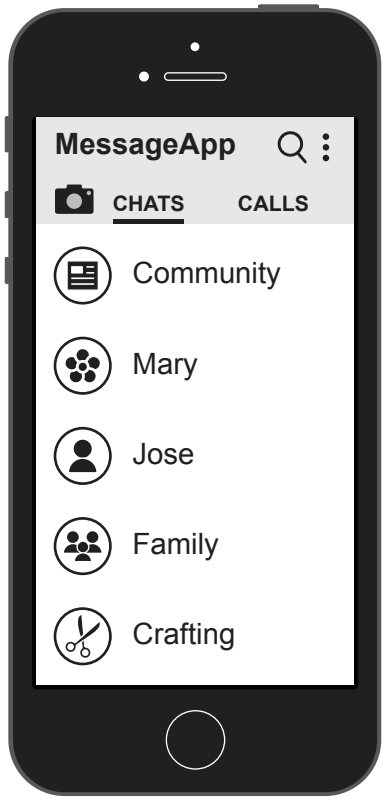

Figure 4: An example of a smartphone with a free messaging app

In 2021, 96 % of Brazilians with access to a smartphone used free internet messaging apps as their only method of communication and obtaining news (see **Figure 4**).

However, these messaging apps are leading to the spread of false information. This is because messages are often forwarded many times, especially when users are using messaging groups that allow messages to be shared between several people. These forwarded messages may not have been written by a member of the group. Being able to check whether the information in the messages is true can be very difficult.

One of the issues that has arisen as a result of false information being spread by such groups is that people in communities far from large towns are refusing medical treatment (such as vaccinations against preventable diseases).

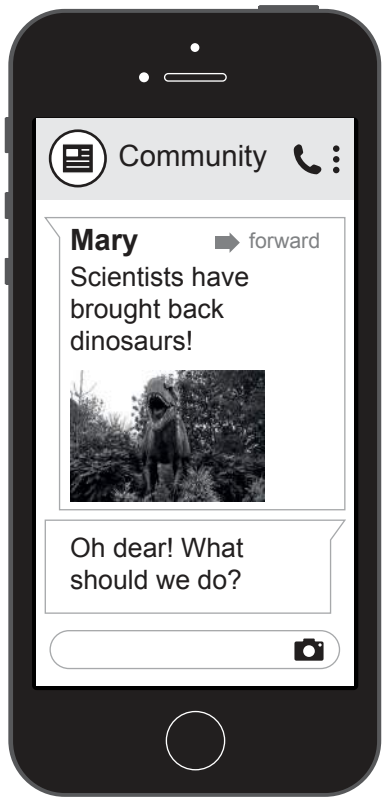

Figure 5: An example of a message spreading false information

The messaging app company has said that, because the messages on its platform are encrypted, there is nothing it can do to remove messages containing false information (see **Figure 5**).

(This question continues on the following page)

https://xtremepape.rs/

(Question 3 continued)

(a) (i) State **two** output devices on a smartphone. [2]

(ii) Identify the steps used in public and private key encryption. [4]

(b) It has been proposed that the following measures could be introduced to reduce the risk of users spreading false information:

- Limiting the size of messaging app groups.
- Limiting the number of times a message can be forwarded.
- Labelling messages as being forwarded.

Analyse this proposal. [6]

(c) To what extent is it the responsibility of the individuals within these communities to address the issue of false information being spread on social media? [8]

https://xtremepape.rs/

4. Jack's fitness business

Jack Chevremont is a personal trainer in Massachusetts, USA. For the last few years he has been providing fitness sessions for clients at home. Jack has grown his business based on personal recommendations.

Jack is considering expanding his business. He has been advised to develop a website to advertise to prospective clients. This website would also allow clients to book their fitness sessions online.

(a) Jack's website has the following URL: https://www.jacksfitnessservices.com

(i) State the domain name. [1]

(ii) State the protocol. [1]

One of Jack's clients has advised him to use cookies and meta tags.

(iii) Identify **two** reasons why Jack's website would use cookies. [2]

(iv) Identify **two** reasons why Jack's website would include meta tags. [2]

(b) Jack keeps the records of his financial transactions with clients in a spreadsheet.

Explain **three** advantages for Jack of keeping financial transactions with clients in a spreadsheet rather than in a database. [6]

(c) Jack's business has recently suffered because he can't always visit his clients in their homes. He is considering changing to personal training via a video-streaming platform.

Evaluate the advantages **and** disadvantages for Jack if he offers personal training via a video-streaming platform instead of travelling to visit his clients in person. [8]

Disclaimer:

Content used in IB assessments is taken from authentic, third-party sources. The views expressed within them belong to their individual authors and/or publishers and do not necessarily reflect the views of the IB.

References:

Figure 1 Anon, n.d. [Vector image of car]. [online] Available at: https://publicdomainvectors.org/en/free-clipart/Green-car-vector-image/10093.html [Accessed 7 March 2022]. Public domain.

Anon, n.d. [Vector image of a building]. [online] Available at: https://publicdomainvectors.org/en/free-clipart/Building-3D-graphics/70653.html [Accessed 7 March 2022]. Public domain.

Figure 5 Mike, 2017. *Brown T-rex statue*. [online] Available at: https://www.pexels.com/photo/brown-t-rex-statue-410856/ [Accessed 7 March 2022]. Source adapted.

All other texts, graphics and illustrations © International Baccalaureate Organization 2023

https://xtremepape.rs/